# Exit slip

Two players are playing 13 Plus. Player A has a 2 and a 7. Player B has a 2 and a 5.

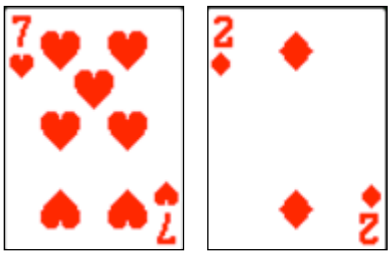

**Player A**

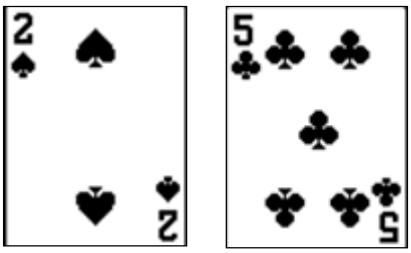

**Player B**

a. Who is more likely to win on the next turn? Explain how you know.

b. How likely is it that Player A will get *exactly* 13 on the next turn? Explain how you know?

c. If you have not already done so, calculate the probability that Player A will get *exactly* 13 on the next turn.


# Exit slip

Two players are playing 13 Plus. Player A has a 2 and a 7. Player B has a 2 and a 5.


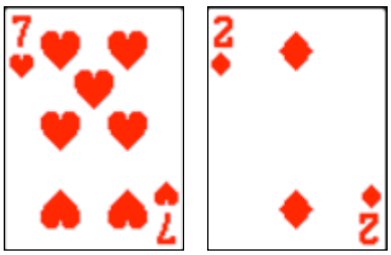

**Player A**

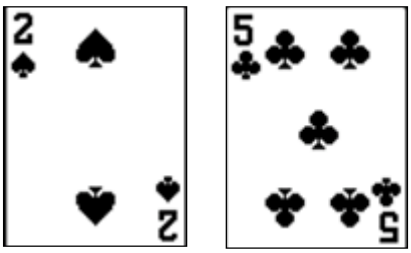

**Player B**

a. Who is more likely to win on the next turn? Explain how you know.

b. How likely is it that Player A will get *exactly* 13 on the next turn? Explain how you know?

c. If you have not already done so, calculate the probability that Player A will get *exactly* 13 on the next turn.